A 수학 [비교] 크기 ①

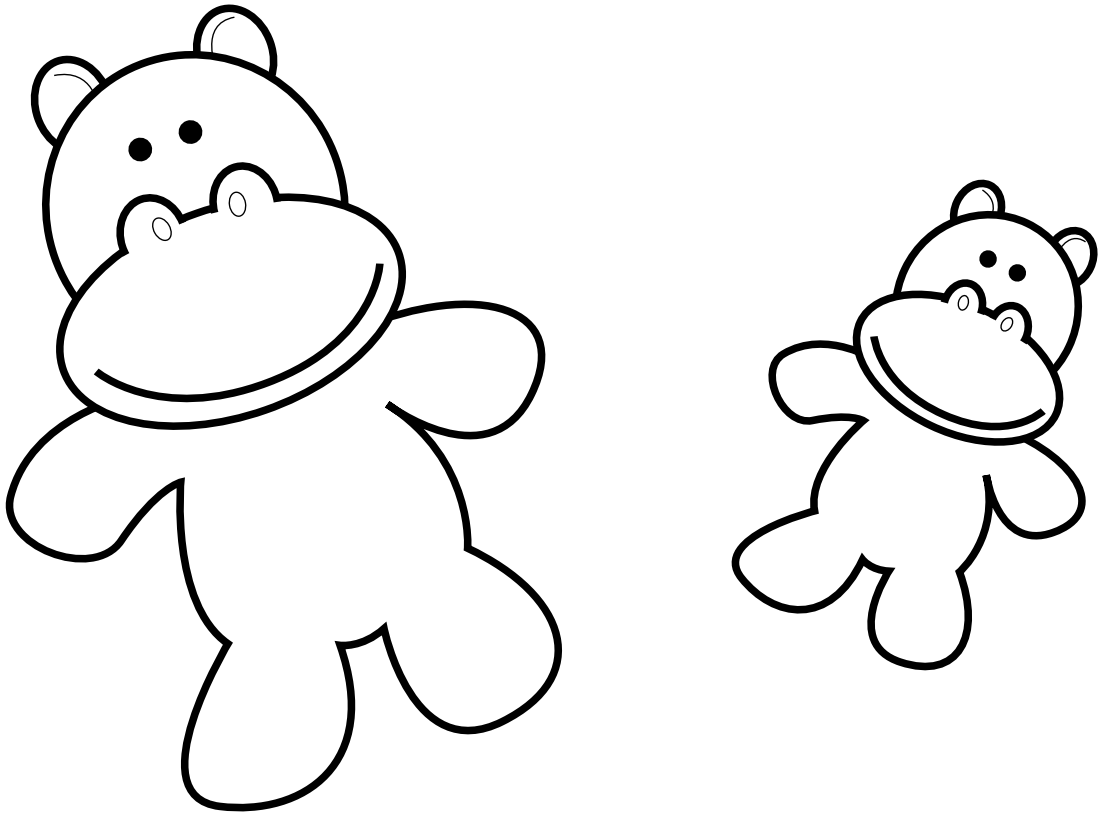

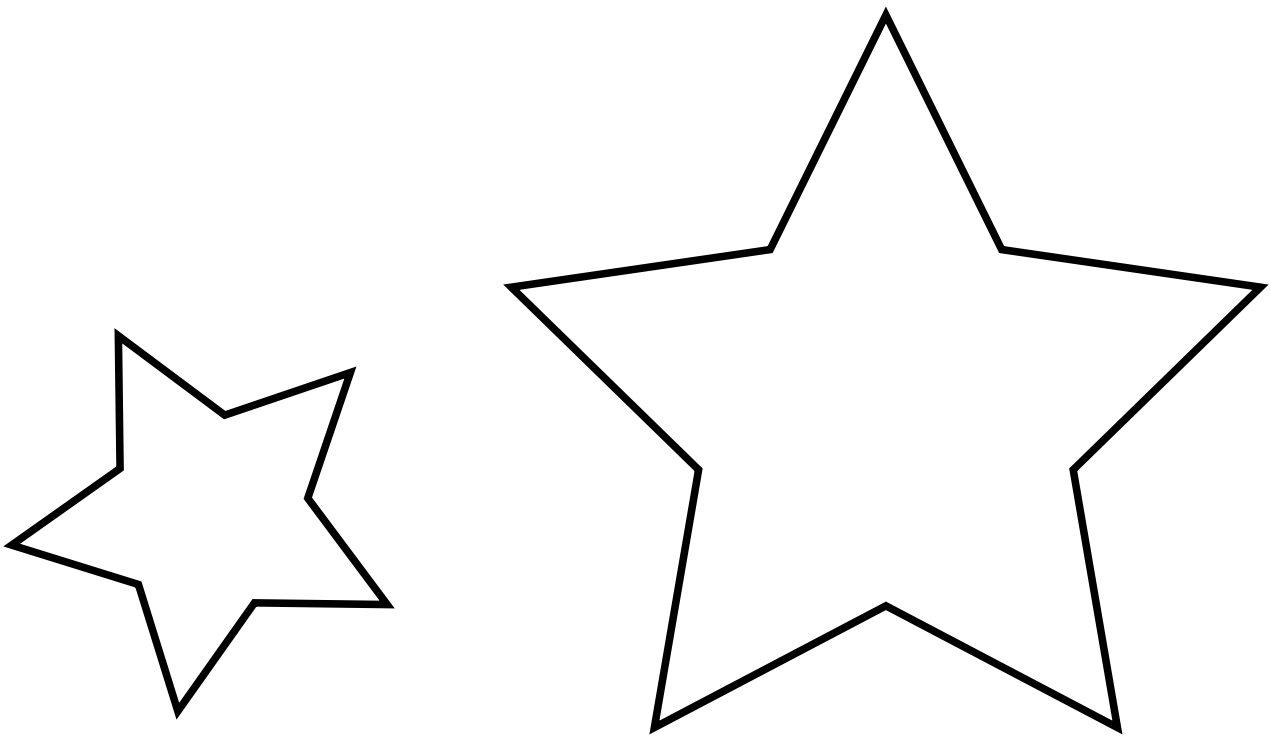

둘 중 더 큰 것을 색칠해 보세요.

A 수학 [비교] 크기 ②

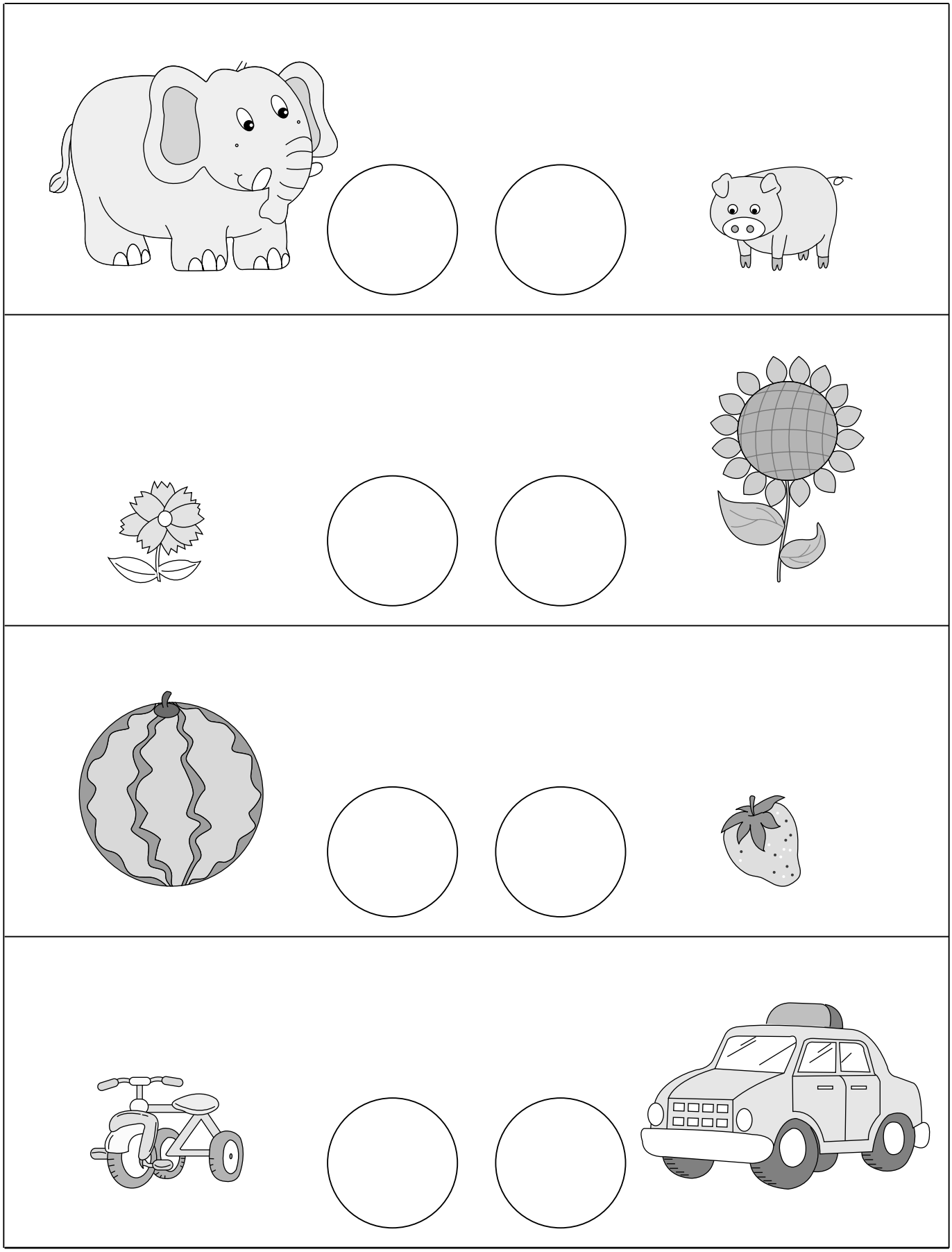

각 줄에서 더 큰 것의 ◯안에 색칠해 보세요.

A 수학 [비교] 크기 ③

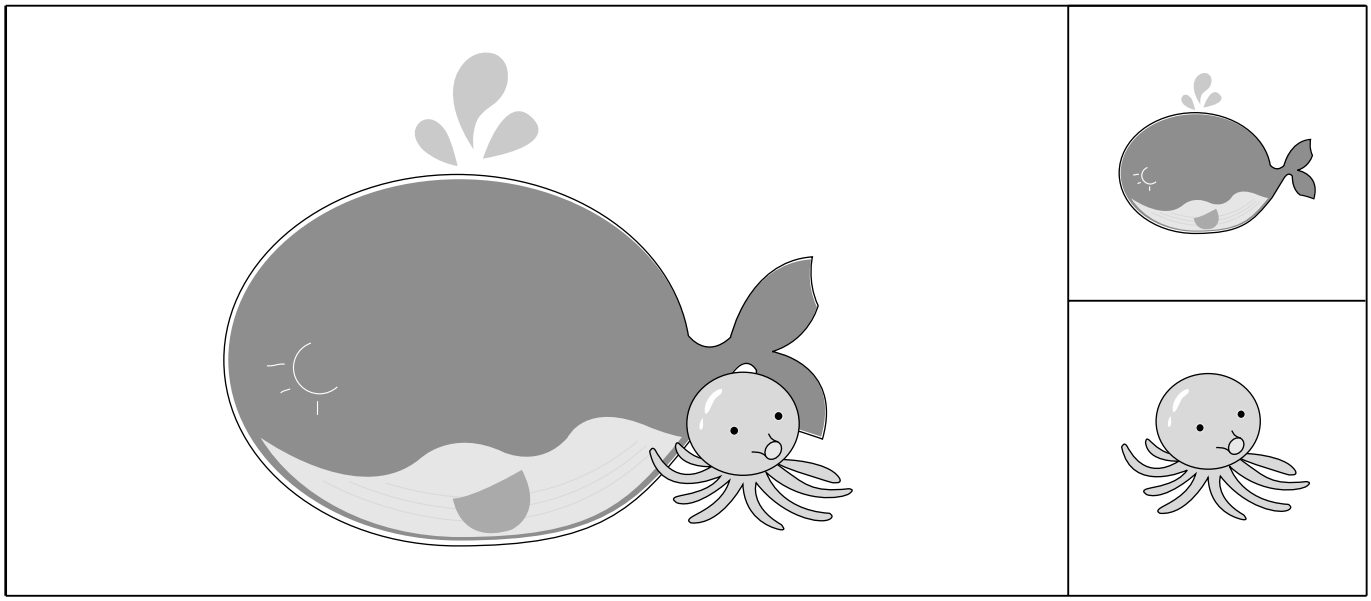

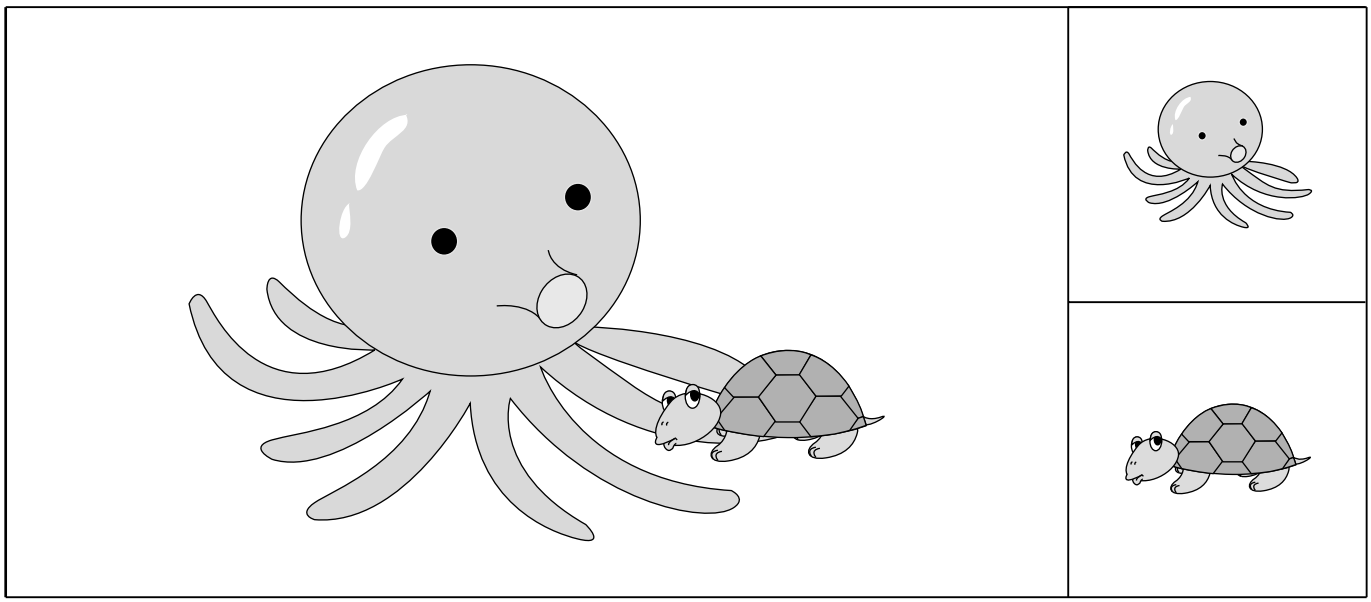

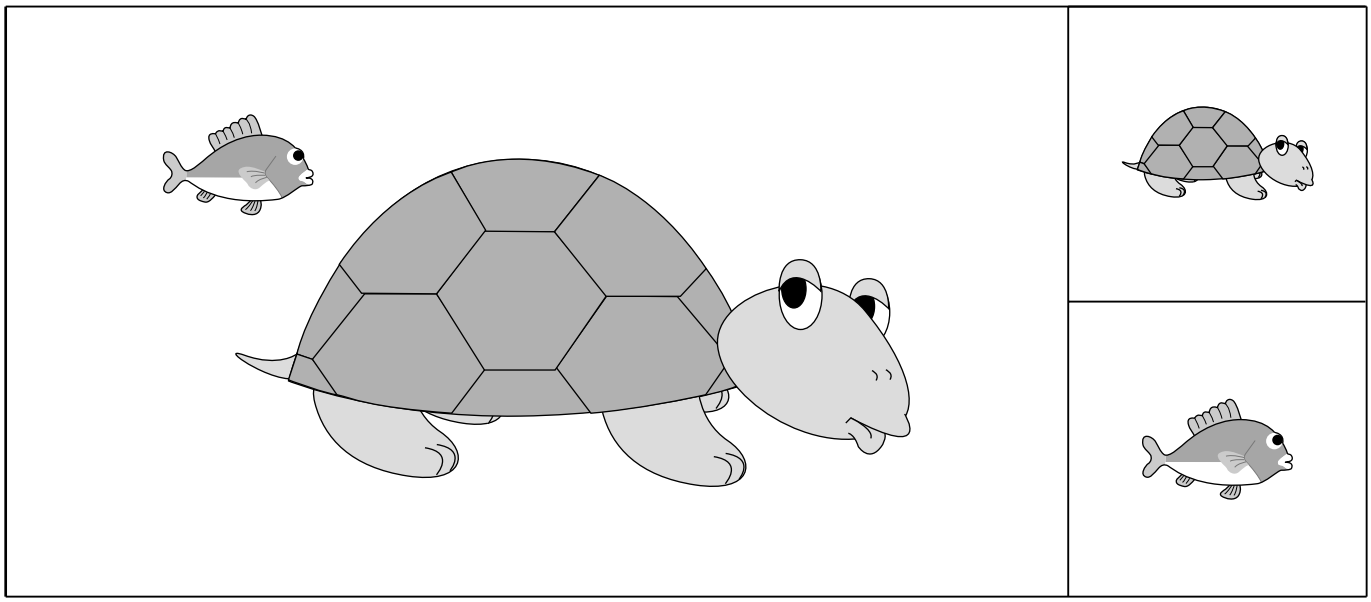

각 줄에서 더 작은 것에 ◯를 그려 보세요.